Name _____ Date _____

Mrs. Roumbos 8R Period _____

Do Now

Directions: While watching the video, match the triangle name to its appropriate picture.

Triangle Name	Picture
A. Isosceles Triangle	_____ 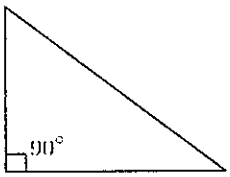
B. Equilateral Triangle	_____ 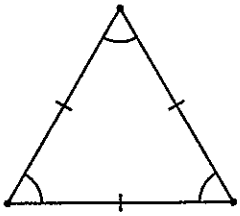
C. Scalene Triangle	_____ 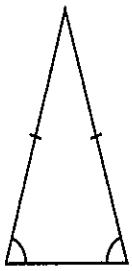
D. Right Triangle	_____ 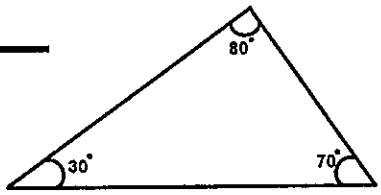
E. Acute Triangle	_____ 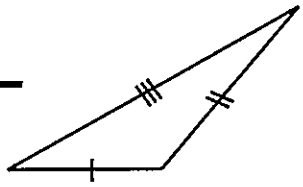
F. Obtuse Triangle	_____ 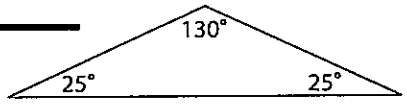