Name Key

Mrs. Roumbos

Date _____

8R Period _____

Do Now

Directions: While watching the video, match the triangle name to its appropriate picture.

Triangle Name	Picture
A. Isosceles Triangle	D 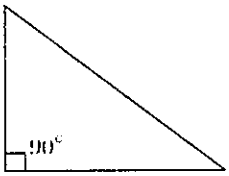
B. Equilateral Triangle	B 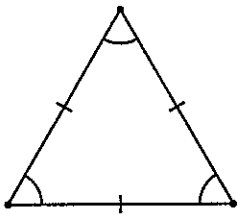
C. Scalene Triangle	A 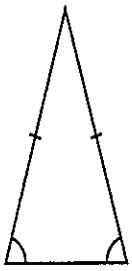
D. Right Triangle	E 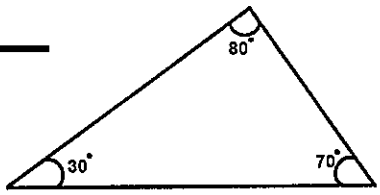
E. Acute Triangle	C 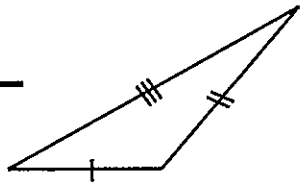
F. Obtuse Triangle	F 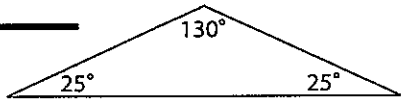